CHAPTER 7 Exercises

Exercise 7.1

Following the given figured bass add roman numerals identifying the point of modulation. Add alto and tenor parts.

(a)

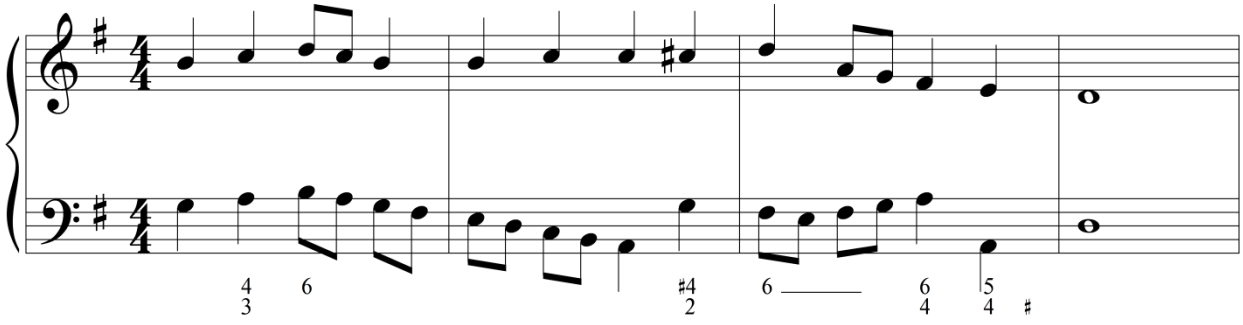

Numerals _____

(b)

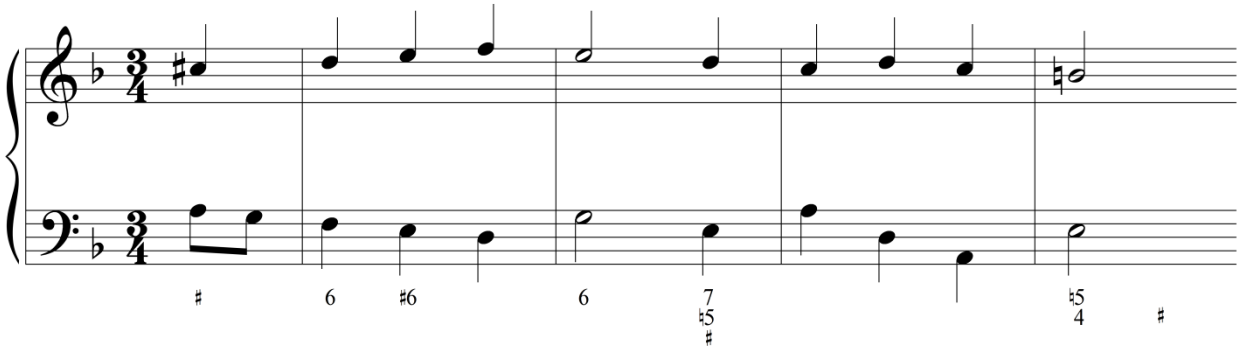

Numerals _____

Exercise 7.2

Add roman numerals to show your chosen harmonisation for the following bass lines. Then add a soprano melody and finally complete parts for alto and tenor voices. Take care with accidentals.

(a)

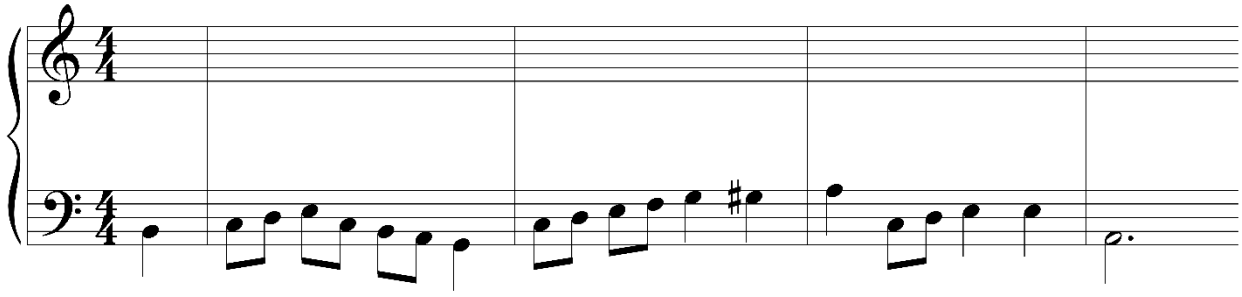

Numerals _____

(b)

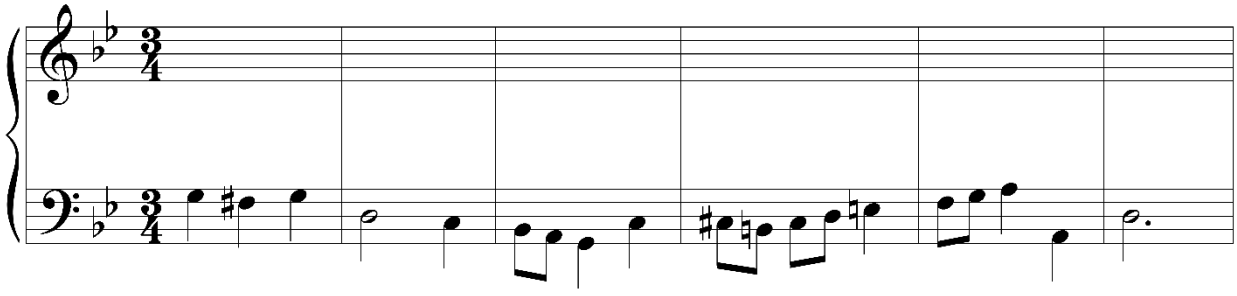

Numerals _____

(c)

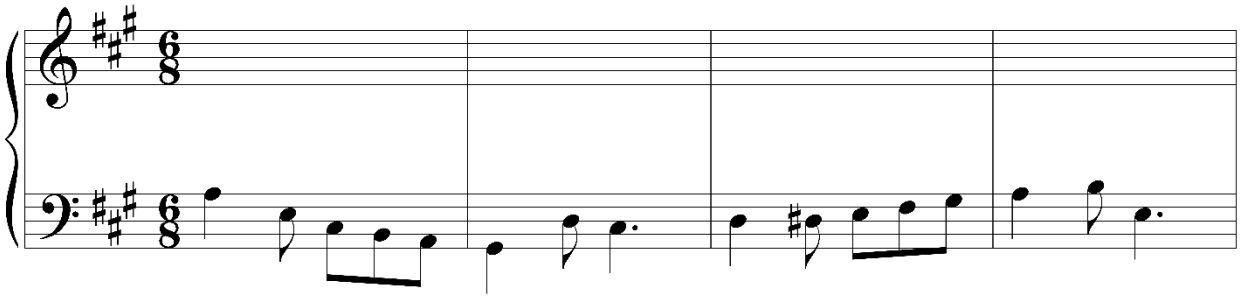

Numerals _____

Exercise 7.3

Sing or play each melody. Identify the point of modulation and complete a bass line. Finally add alto and tenor parts.

(a)

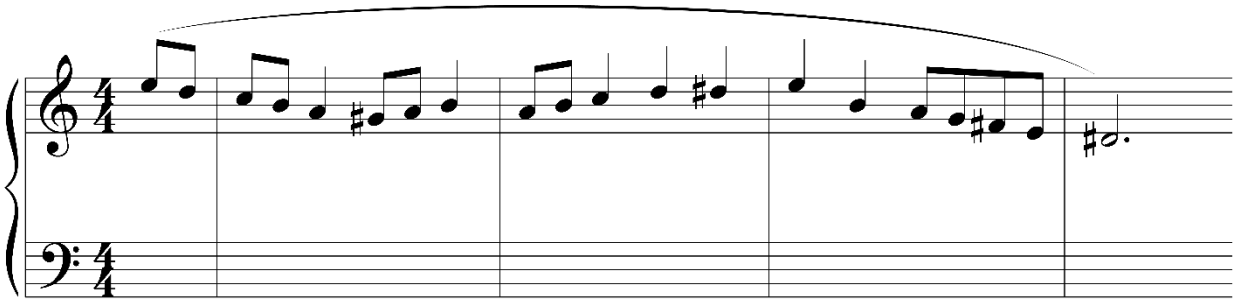

Numerals _____

(b)

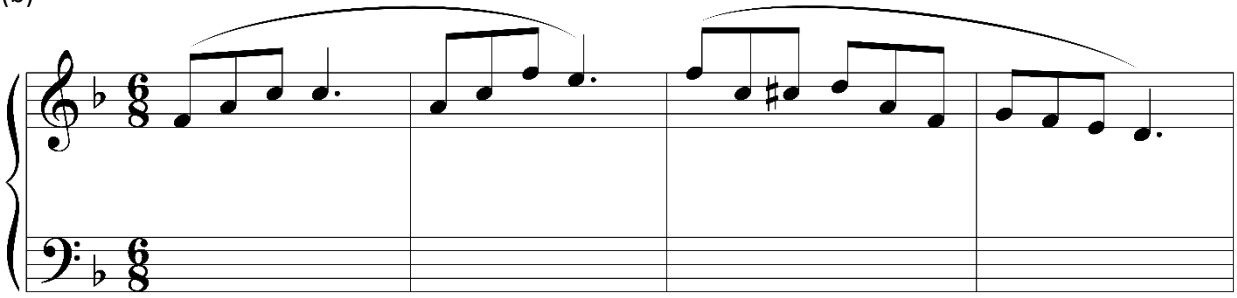

Numerals _____

(c)

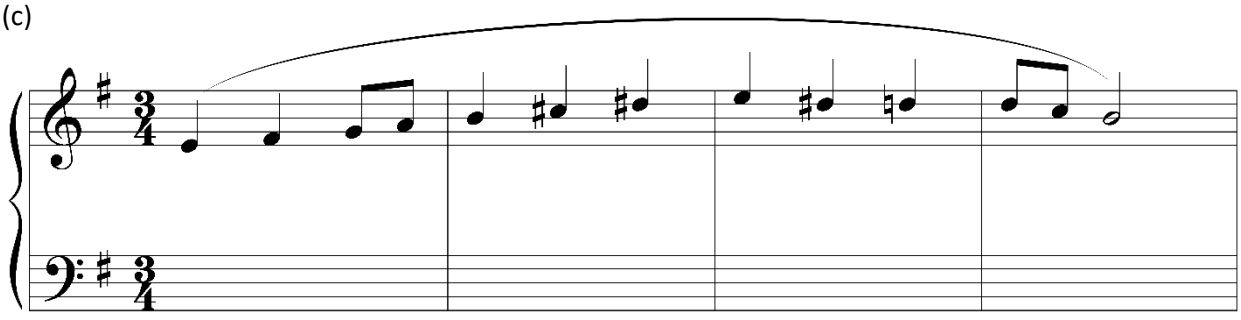

Numerals _____